Finding Range

Name:

Find the range of each set of numbers.

1) 52 , 37 , 67 , 70 , 80

2) 86 , 6 , 88 , 91 , 75 , 40

3) 10 , 94 , 49 , 23 , 93

4) 89 , 49 , 28 , 35 , 71 , 69 , 62

5) 82 , 52 , 53 , 91 , 56 , 43 , 12

6) 59 , 46 , 79 , 85 , 25 , 9 , 55 , 26

7) 63 , 92 , 74 , 57 , 28

8) 91 , 19 , 96 , 82 , 47 , 71 , 59 , 80 , 81

9) 76 , 3 , 18 , 1 , 19 , 21

10) 64 , 35 , 89 , 95 , 25 , 93

11) 10 , 59 , 78 , 9 , 81 , 41 , 7 , 20 , 19

12) 53 , 84 , 74 , 43 , 96 , 1

13) 53 , 35 , 26 , 12 , 29 , 100

14) 7 , 9 , 99 , 70 , 49 , 13

15) 10 , 59 , 82 , 41 , 60 , 93 , 14

Answers

1. _____
2. _____
3. _____
4. _____
5. _____
6. _____
7. _____
8. _____
9. _____
10. _____
11. _____
12. _____
13. _____
14. _____
15. _____

1-10	93	87	80	73	67	60	53	47	40	33
11-15	27	20	13	7	0					

Finding Range

Name: **Answer Key**

Find the range of each set of numbers.

1) 52 , 37 , 67 , 70 , 80

2) 86 , 6 , 88 , 91 , 75 , 40

3) 10 , 94 , 49 , 23 , 93

4) 89 , 49 , 28 , 35 , 71 , 69 , 62

5) 82 , 52 , 53 , 91 , 56 , 43 , 12

6) 59 , 46 , 79 , 85 , 25 , 9 , 55 , 26

7) 63 , 92 , 74 , 57 , 28

8) 91 , 19 , 96 , 82 , 47 , 71 , 59 , 80 , 81

9) 76 , 3 , 18 , 1 , 19 , 21

10) 64 , 35 , 89 , 95 , 25 , 93

11) 10 , 59 , 78 , 9 , 81 , 41 , 7 , 20 , 19

12) 53 , 84 , 74 , 43 , 96 , 1

13) 53 , 35 , 26 , 12 , 29 , 100

14) 7 , 9 , 99 , 70 , 49 , 13

15) 10 , 59 , 82 , 41 , 60 , 93 , 14

Answers

1. **43**
2. **85**
3. **84**
4. **61**
5. **79**
6. **76**
7. **64**
8. **77**
9. **75**
10. **70**
11. **74**
12. **95**
13. **88**
14. **92**
15. **83**

1-10	93	87	80	73	67	60	53	47	40	33
11-15	27	20	13	7	0					

Finding Range

Name:

Find the range of each set of numbers.

1) 82 , 99 , 16 , 30 , 2 , 92 , 74 , 20 , 73

2) 69 , 62 , 34 , 58 , 87 , 4 , 54 , 5

3) 97 , 33 , 74 , 70 , 60 , 19

4) 26 , 99 , 77 , 49 , 7 , 94 , 69 , 87 , 3

5) 69 , 38 , 48 , 1 , 20 , 60

6) 95 , 14 , 87 , 48 , 15

7) 48 , 51 , 91 , 54 , 93

8) 52 , 15 , 35 , 43 , 38 , 46 , 30 , 4

9) 11 , 40 , 51 , 93 , 87 , 81 , 49 , 59

10) 91 , 52 , 96 , 71 , 58 , 51 , 46 , 94 , 95

11) 41 , 48 , 33 , 66 , 72 , 15

12) 16 , 50 , 84 , 41 , 74 , 23 , 73

13) 97 , 21 , 100 , 96 , 96 , 68 , 84 , 26 , 92

14) 22 , 49 , 86 , 52 , 86 , 49 , 26

15) 83 , 8 , 20 , 5 , 42 , 82 , 87

Answers

1. _____
2. _____
3. _____
4. _____
5. _____
6. _____
7. _____
8. _____
9. _____
10. _____
11. _____
12. _____
13. _____
14. _____
15. _____

1-10	93	87	80	73	67	60	53	47	40	33
11-15	27	20	13	7	0					

Finding Range

Name: **Answer Key**

Find the range of each set of numbers.

1) 82 , 99 , 16 , 30 , 2 , 92 , 74 , 20 , 73

2) 69 , 62 , 34 , 58 , 87 , 4 , 54 , 5

3) 97 , 33 , 74 , 70 , 60 , 19

4) 26 , 99 , 77 , 49 , 7 , 94 , 69 , 87 , 3

5) 69 , 38 , 48 , 1 , 20 , 60

6) 95 , 14 , 87 , 48 , 15

7) 48 , 51 , 91 , 54 , 93

8) 52 , 15 , 35 , 43 , 38 , 46 , 30 , 4

9) 11 , 40 , 51 , 93 , 87 , 81 , 49 , 59

10) 91 , 52 , 96 , 71 , 58 , 51 , 46 , 94 , 95

11) 41 , 48 , 33 , 66 , 72 , 15

12) 16 , 50 , 84 , 41 , 74 , 23 , 73

13) 97 , 21 , 100 , 96 , 96 , 68 , 84 , 26 , 92

14) 22 , 49 , 86 , 52 , 86 , 49 , 26

15) 83 , 8 , 20 , 5 , 42 , 82 , 87

Answers

1. **97**
2. **83**
3. **78**
4. **96**
5. **68**
6. **81**
7. **45**
8. **48**
9. **82**
10. **50**
11. **57**
12. **68**
13. **79**
14. **64**
15. **82**

1-10	93	87	80	73	67	60	53	47	40	33
11-15	27	20	13	7	0					

Finding Range

Name:

Find the range of each set of numbers.

1) 37 , 51 , 43 , 53 , 27 , 5 , 75

2) 61 , 16 , 94 , 34 , 62 , 25 , 40

3) 42 , 33 , 53 , 59 , 57 , 98

4) 8 , 77 , 99 , 78 , 97 , 29

5) 73 , 27 , 66 , 97 , 82

6) 45 , 5 , 26 , 17 , 56 , 53 , 22 , 33 , 1

7) 83 , 7 , 68 , 67 , 58 , 1 , 34 , 67

8) 25 , 36 , 55 , 92 , 94 , 63 , 81 , 57 , 24

9) 86 , 29 , 32 , 23 , 48

10) 80 , 73 , 16 , 56 , 2 , 35 , 6 , 61

11) 85 , 13 , 24 , 64 , 28 , 17 , 100 , 43 , 13

12) 53 , 46 , 88 , 56 , 6

13) 29 , 15 , 61 , 18 , 76 , 20

14) 81 , 91 , 61 , 38 , 52 , 12 , 37 , 69 , 73

15) 20 , 43 , 69 , 2 , 50 , 64

Answers

1. _____
2. _____
3. _____
4. _____
5. _____
6. _____
7. _____
8. _____
9. _____
10. _____
11. _____
12. _____
13. _____
14. _____
15. _____

1-10	93	87	80	73	67	60	53	47	40	33
11-15	27	20	13	7	0					

Finding Range

Name: **Answer Key**

Find the range of each set of numbers.

1) 37 , 51 , 43 , 53 , 27 , 5 , 75

2) 61 , 16 , 94 , 34 , 62 , 25 , 40

3) 42 , 33 , 53 , 59 , 57 , 98

4) 8 , 77 , 99 , 78 , 97 , 29

5) 73 , 27 , 66 , 97 , 82

6) 45 , 5 , 26 , 17 , 56 , 53 , 22 , 33 , 1

7) 83 , 7 , 68 , 67 , 58 , 1 , 34 , 67

8) 25 , 36 , 55 , 92 , 94 , 63 , 81 , 57 , 24

9) 86 , 29 , 32 , 23 , 48

10) 80 , 73 , 16 , 56 , 2 , 35 , 6 , 61

11) 85 , 13 , 24 , 64 , 28 , 17 , 100 , 43 , 13

12) 53 , 46 , 88 , 56 , 6

13) 29 , 15 , 61 , 18 , 76 , 20

14) 81 , 91 , 61 , 38 , 52 , 12 , 37 , 69 , 73

15) 20 , 43 , 69 , 2 , 50 , 64

Answers

1. **70**
2. **78**
3. **65**
4. **91**
5. **70**
6. **55**
7. **82**
8. **70**
9. **63**
10. **78**
11. **87**
12. **82**
13. **61**
14. **79**
15. **67**

1-10	93	87	80	73	67	60	53	47	40	33
11-15	27	20	13	7	0					

Finding Range

Name:

Find the range of each set of numbers.

1) 98 , 96 , 87 , 100 , 96 , 71

2) 22 , 79 , 15 , 1 , 99 , 99 , 11 , 67

3) 53 , 67 , 89 , 76 , 9 , 81

4) 3 , 95 , 92 , 95 , 31 , 76

5) 77 , 47 , 91 , 18 , 31

6) 19 , 78 , 9 , 75 , 7 , 85 , 40

7) 58 , 58 , 58 , 86 , 19 , 68 , 40 , 29

8) 39 , 35 , 40 , 24 , 95

9) 70 , 63 , 45 , 96 , 49 , 46

10) 94 , 93 , 26 , 53 , 7 , 50 , 32 , 99 , 96

11) 8 , 19 , 84 , 4 , 13 , 4 , 55 , 23

12) 36 , 57 , 31 , 21 , 69 , 53 , 87 , 60 , 68

13) 96 , 87 , 59 , 88 , 92 , 58 , 47 , 52 , 51

14) 77 , 62 , 28 , 27 , 30

15) 26 , 80 , 69 , 97 , 23 , 52 , 97 , 46 , 27

Answers

1. _____
2. _____
3. _____
4. _____
5. _____
6. _____
7. _____
8. _____
9. _____
10. _____
11. _____
12. _____
13. _____
14. _____
15. _____

1-10	93	87	80	73	67	60	53	47	40	33
11-15	27	20	13	7	0					

Finding Range

Name: **Answer Key**

Find the range of each set of numbers.

1) 98 , 96 , 87 , 100 , 96 , 71

2) 22 , 79 , 15 , 1 , 99 , 99 , 11 , 67

3) 53 , 67 , 89 , 76 , 9 , 81

4) 3 , 95 , 92 , 95 , 31 , 76

5) 77 , 47 , 91 , 18 , 31

6) 19 , 78 , 9 , 75 , 7 , 85 , 40

7) 58 , 58 , 58 , 86 , 19 , 68 , 40 , 29

8) 39 , 35 , 40 , 24 , 95

9) 70 , 63 , 45 , 96 , 49 , 46

10) 94 , 93 , 26 , 53 , 7 , 50 , 32 , 99 , 96

11) 8 , 19 , 84 , 4 , 13 , 4 , 55 , 23

12) 36 , 57 , 31 , 21 , 69 , 53 , 87 , 60 , 68

13) 96 , 87 , 59 , 88 , 92 , 58 , 47 , 52 , 51

14) 77 , 62 , 28 , 27 , 30

15) 26 , 80 , 69 , 97 , 23 , 52 , 97 , 46 , 27

Answers

1. **29**
2. **98**
3. **80**
4. **92**
5. **73**
6. **78**
7. **67**
8. **71**
9. **51**
10. **92**
11. **80**
12. **66**
13. **49**
14. **50**
15. **74**

1-10	93	87	80	73	67	60	53	47	40	33
11-15	27	20	13	7	0					

Finding Range

Name:

Find the range of each set of numbers.

1) 69 , 53 , 76 , 71 , 76 , 82 , 22

2) 82 , 46 , 52 , 18 , 81 , 91 , 75 , 71 , 34

3) 26 , 60 , 41 , 92 , 2 , 62 , 80 , 90 , 87

4) 19 , 16 , 62 , 33 , 91 , 28 , 7 , 97 , 74

5) 85 , 93 , 81 , 51 , 1 , 4

6) 47 , 70 , 10 , 84 , 58 , 82 , 47 , 19

7) 51 , 66 , 60 , 11 , 5 , 77 , 46 , 7 , 83

8) 86 , 12 , 52 , 58 , 30 , 83 , 81 , 63 , 67

9) 56 , 1 , 81 , 27 , 5 , 45 , 14

10) 78 , 64 , 55 , 73 , 76 , 25 , 49

11) 42 , 49 , 82 , 4 , 97 , 2 , 41

12) 94 , 42 , 30 , 83 , 34

13) 1 , 83 , 27 , 10 , 80 , 42 , 35

14) 82 , 90 , 14 , 8 , 79 , 34 , 72 , 97

15) 88 , 53 , 43 , 81 , 32 , 13 , 3 , 7

Answers

1. _____
2. _____
3. _____
4. _____
5. _____
6. _____
7. _____
8. _____
9. _____
10. _____
11. _____
12. _____
13. _____
14. _____
15. _____

1-10	93	87	80	73	67	60	53	47	40	33
11-15	27	20	13	7	0					

Finding Range

Name: **Answer Key**

Find the range of each set of numbers.

1) 69 , 53 , 76 , 71 , 76 , 82 , 22

2) 82 , 46 , 52 , 18 , 81 , 91 , 75 , 71 , 34

3) 26 , 60 , 41 , 92 , 2 , 62 , 80 , 90 , 87

4) 19 , 16 , 62 , 33 , 91 , 28 , 7 , 97 , 74

5) 85 , 93 , 81 , 51 , 1 , 4

6) 47 , 70 , 10 , 84 , 58 , 82 , 47 , 19

7) 51 , 66 , 60 , 11 , 5 , 77 , 46 , 7 , 83

8) 86 , 12 , 52 , 58 , 30 , 83 , 81 , 63 , 67

9) 56 , 1 , 81 , 27 , 5 , 45 , 14

10) 78 , 64 , 55 , 73 , 76 , 25 , 49

11) 42 , 49 , 82 , 4 , 97 , 2 , 41

12) 94 , 42 , 30 , 83 , 34

13) 1 , 83 , 27 , 10 , 80 , 42 , 35

14) 82 , 90 , 14 , 8 , 79 , 34 , 72 , 97

15) 88 , 53 , 43 , 81 , 32 , 13 , 3 , 7

Answers

1. **60**
2. **73**
3. **90**
4. **90**
5. **92**
6. **74**
7. **78**
8. **74**
9. **80**
10. **53**
11. **95**
12. **64**
13. **82**
14. **89**
15. **85**

1-10	93	87	80	73	67	60	53	47	40	33
11-15	27	20	13	7	0					

Finding Range

Name:

Find the range of each set of numbers.

1) 83 , 86 , 89 , 31 , 16 , 10

2) 45 , 61 , 63 , 25 , 17 , 15 , 86 , 49 , 89

3) 79 , 7 , 84 , 5 , 67 , 80 , 63

4) 52 , 67 , 59 , 56 , 54

5) 90 , 87 , 24 , 40 , 100 , 16 , 42 , 27

6) 84 , 18 , 14 , 74 , 12 , 31

7) 50 , 63 , 84 , 51 , 29

8) 36 , 79 , 100 , 100 , 94 , 86 , 8 , 96 , 45

9) 52 , 1 , 52 , 74 , 39 , 55 , 37 , 96 , 35

10) 65 , 36 , 94 , 61 , 95

11) 30 , 44 , 78 , 84 , 33 , 56 , 98 , 62

12) 40 , 38 , 83 , 99 , 60 , 29 , 81

13) 48 , 80 , 21 , 75 , 28 , 22

14) 55 , 24 , 77 , 99 , 75 , 75 , 69 , 78 , 90

15) 19 , 15 , 91 , 59 , 85 , 13 , 90

Answers

1. _____
2. _____
3. _____
4. _____
5. _____
6. _____
7. _____
8. _____
9. _____
10. _____
11. _____
12. _____
13. _____
14. _____
15. _____

1-10	93	87	80	73	67	60	53	47	40	33
11-15	27	20	13	7	0					

Finding Range

Name: **Answer Key**

Find the range of each set of numbers.

1) 83 , 86 , 89 , 31 , 16 , 10

2) 45 , 61 , 63 , 25 , 17 , 15 , 86 , 49 , 89

3) 79 , 7 , 84 , 5 , 67 , 80 , 63

4) 52 , 67 , 59 , 56 , 54

5) 90 , 87 , 24 , 40 , 100 , 16 , 42 , 27

6) 84 , 18 , 14 , 74 , 12 , 31

7) 50 , 63 , 84 , 51 , 29

8) 36 , 79 , 100 , 100 , 94 , 86 , 8 , 96 , 45

9) 52 , 1 , 52 , 74 , 39 , 55 , 37 , 96 , 35

10) 65 , 36 , 94 , 61 , 95

11) 30 , 44 , 78 , 84 , 33 , 56 , 98 , 62

12) 40 , 38 , 83 , 99 , 60 , 29 , 81

13) 48 , 80 , 21 , 75 , 28 , 22

14) 55 , 24 , 77 , 99 , 75 , 75 , 69 , 78 , 90

15) 19 , 15 , 91 , 59 , 85 , 13 , 90

Answers

1. **79**
2. **74**
3. **79**
4. **15**
5. **84**
6. **72**
7. **55**
8. **92**
9. **95**
10. **59**
11. **68**
12. **70**
13. **59**
14. **75**
15. **78**

1-10	93	87	80	73	67	60	53	47	40	33
11-15	27	20	13	7	0					

Finding Range

Name:

Find the range of each set of numbers.

1) 85 , 42 , 40 , 43 , 91 , 45 , 60 , 83

2) 65 , 30 , 77 , 54 , 1 , 41 , 15 , 3

3) 18 , 51 , 75 , 4 , 17 , 24 , 13 , 76

4) 75 , 96 , 24 , 1 , 73 , 75

5) 93 , 85 , 8 , 71 , 18

6) 30 , 44 , 76 , 21 , 39 , 85 , 6 , 89 , 9

7) 21 , 97 , 13 , 18 , 95

8) 69 , 29 , 94 , 99 , 91 , 55 , 86 , 2 , 91

9) 54 , 61 , 25 , 92 , 17 , 23

10) 34 , 51 , 95 , 9 , 11

11) 16 , 98 , 67 , 50 , 86 , 69 , 26 , 8 , 37

12) 62 , 80 , 4 , 1 , 32

13) 27 , 100 , 46 , 25 , 96

14) 86 , 36 , 1 , 33 , 4 , 62 , 74 , 36 , 52

15) 73 , 79 , 11 , 1 , 12 , 97 , 72

Answers

1. _____
2. _____
3. _____
4. _____
5. _____
6. _____
7. _____
8. _____
9. _____
10. _____
11. _____
12. _____
13. _____
14. _____
15. _____

1-10	93	87	80	73	67	60	53	47	40	33
11-15	27	20	13	7	0					

Finding Range

Name: **Answer Key**

Find the range of each set of numbers.

1) 85 , 42 , 40 , 43 , 91 , 45 , 60 , 83

2) 65 , 30 , 77 , 54 , 1 , 41 , 15 , 3

3) 18 , 51 , 75 , 4 , 17 , 24 , 13 , 76

4) 75 , 96 , 24 , 1 , 73 , 75

5) 93 , 85 , 8 , 71 , 18

6) 30 , 44 , 76 , 21 , 39 , 85 , 6 , 89 , 9

7) 21 , 97 , 13 , 18 , 95

8) 69 , 29 , 94 , 99 , 91 , 55 , 86 , 2 , 91

9) 54 , 61 , 25 , 92 , 17 , 23

10) 34 , 51 , 95 , 9 , 11

11) 16 , 98 , 67 , 50 , 86 , 69 , 26 , 8 , 37

12) 62 , 80 , 4 , 1 , 32

13) 27 , 100 , 46 , 25 , 96

14) 86 , 36 , 1 , 33 , 4 , 62 , 74 , 36 , 52

15) 73 , 79 , 11 , 1 , 12 , 97 , 72

Answers

1. **51**
2. **76**
3. **72**
4. **95**
5. **85**
6. **83**
7. **84**
8. **97**
9. **75**
10. **86**
11. **90**
12. **79**
13. **75**
14. **85**
15. **96**

1-10	93	87	80	73	67	60	53	47	40	33
11-15	27	20	13	7	0					

Finding Range

Name:

Find the range of each set of numbers.

1) 35 , 67 , 42 , 39 , 16 , 79

2) 16 , 37 , 7 , 64 , 21 , 66 , 43

3) 94 , 83 , 29 , 1 , 95 , 2 , 17 , 82 , 64

4) 34 , 55 , 51 , 36 , 7 , 29 , 93 , 36

5) 20 , 69 , 3 , 97 , 69 , 91 , 46

6) 4 , 9 , 41 , 78 , 46 , 19

7) 94 , 31 , 37 , 20 , 44 , 88

8) 20 , 38 , 52 , 6 , 60 , 28 , 20 , 26

9) 27 , 63 , 31 , 45 , 3 , 27 , 50

10) 91 , 18 , 2 , 41 , 84 , 52 , 51 , 96 , 73

11) 97 , 96 , 35 , 47 , 60 , 70 , 6 , 84

12) 77 , 86 , 13 , 90 , 67 , 10 , 21

13) 31 , 34 , 18 , 95 , 34 , 72 , 33 , 52

14) 13 , 35 , 42 , 11 , 62 , 52 , 29 , 48 , 2

15) 91 , 89 , 51 , 36 , 21 , 38

Answers

1. _____
2. _____
3. _____
4. _____
5. _____
6. _____
7. _____
8. _____
9. _____
10. _____
11. _____
12. _____
13. _____
14. _____
15. _____

1-10	93	87	80	73	67	60	53	47	40	33
11-15	27	20	13	7	0					

Finding Range

Name: **Answer Key**

Find the range of each set of numbers.

1) 35 , 67 , 42 , 39 , 16 , 79

2) 16 , 37 , 7 , 64 , 21 , 66 , 43

3) 94 , 83 , 29 , 1 , 95 , 2 , 17 , 82 , 64

4) 34 , 55 , 51 , 36 , 7 , 29 , 93 , 36

5) 20 , 69 , 3 , 97 , 69 , 91 , 46

6) 4 , 9 , 41 , 78 , 46 , 19

7) 94 , 31 , 37 , 20 , 44 , 88

8) 20 , 38 , 52 , 6 , 60 , 28 , 20 , 26

9) 27 , 63 , 31 , 45 , 3 , 27 , 50

10) 91 , 18 , 2 , 41 , 84 , 52 , 51 , 96 , 73

11) 97 , 96 , 35 , 47 , 60 , 70 , 6 , 84

12) 77 , 86 , 13 , 90 , 67 , 10 , 21

13) 31 , 34 , 18 , 95 , 34 , 72 , 33 , 52

14) 13 , 35 , 42 , 11 , 62 , 52 , 29 , 48 , 2

15) 91 , 89 , 51 , 36 , 21 , 38

Answers

1. **63**
2. **59**
3. **94**
4. **86**
5. **94**
6. **74**
7. **74**
8. **54**
9. **60**
10. **94**
11. **91**
12. **80**
13. **77**
14. **60**
15. **70**

1-10	93	87	80	73	67	60	53	47	40	33
11-15	27	20	13	7	0					

Finding Range

Name:

Find the range of each set of numbers.

1) 6 , 52 , 73 , 16 , 27 , 95 , 49 , 44

2) 94 , 45 , 54 , 29 , 38

3) 2 , 5 , 41 , 24 , 28 , 8 , 94

4) 35 , 60 , 16 , 84 , 32 , 57 , 48 , 6

5) 28 , 26 , 57 , 4 , 88

6) 61 , 38 , 32 , 46 , 96 , 75 , 43

7) 43 , 4 , 69 , 86 , 43 , 27

8) 57 , 11 , 83 , 60 , 31 , 26

9) 94 , 30 , 23 , 21 , 16 , 87 , 29 , 26

10) 82 , 55 , 84 , 57 , 65 , 83 , 81 , 60 , 87

11) 55 , 63 , 40 , 74 , 66 , 29 , 11 , 91 , 33

12) 40 , 17 , 55 , 24 , 23 , 48 , 80

13) 98 , 24 , 49 , 5 , 2 , 9

14) 11 , 29 , 1 , 54 , 97

15) 68 , 100 , 6 , 13 , 1

Answers

1. _____
2. _____
3. _____
4. _____
5. _____
6. _____
7. _____
8. _____
9. _____
10. _____
11. _____
12. _____
13. _____
14. _____
15. _____

1-10	93	87	80	73	67	60	53	47	40	33
11-15	27	20	13	7	0					

Finding Range

Name: **Answer Key**

Find the range of each set of numbers.

1) 6 , 52 , 73 , 16 , 27 , 95 , 49 , 44

2) 94 , 45 , 54 , 29 , 38

3) 2 , 5 , 41 , 24 , 28 , 8 , 94

4) 35 , 60 , 16 , 84 , 32 , 57 , 48 , 6

5) 28 , 26 , 57 , 4 , 88

6) 61 , 38 , 32 , 46 , 96 , 75 , 43

7) 43 , 4 , 69 , 86 , 43 , 27

8) 57 , 11 , 83 , 60 , 31 , 26

9) 94 , 30 , 23 , 21 , 16 , 87 , 29 , 26

10) 82 , 55 , 84 , 57 , 65 , 83 , 81 , 60 , 87

11) 55 , 63 , 40 , 74 , 66 , 29 , 11 , 91 , 33

12) 40 , 17 , 55 , 24 , 23 , 48 , 80

13) 98 , 24 , 49 , 5 , 2 , 9

14) 11 , 29 , 1 , 54 , 97

15) 68 , 100 , 6 , 13 , 1

Answers

1. **89**
2. **65**
3. **92**
4. **78**
5. **84**
6. **64**
7. **82**
8. **72**
9. **78**
10. **32**
11. **80**
12. **63**
13. **96**
14. **96**
15. **99**

1-10	93	87	80	73	67	60	53	47	40	33
11-15	27	20	13	7	0					

Finding Range

Name:

Find the range of each set of numbers.

1) 36 , 57 , 88 , 20 , 37 , 10 , 9 , 87

2) 56 , 80 , 32 , 42 , 89 , 79 , 60 , 17

3) 16 , 54 , 25 , 5 , 4 , 73

4) 78 , 11 , 78 , 91 , 9 , 42 , 5

5) 50 , 24 , 99 , 76 , 42

6) 50 , 9 , 35 , 20 , 19 , 4 , 14 , 44

7) 64 , 54 , 39 , 48 , 98 , 75 , 30 , 75

8) 64 , 93 , 53 , 87 , 7 , 9 , 96

9) 11 , 27 , 40 , 64 , 66 , 20 , 82

10) 37 , 78 , 44 , 81 , 81 , 18 , 71 , 40 , 46

11) 2 , 73 , 77 , 3 , 86 , 22 , 80 , 53

12) 41 , 47 , 59 , 10 , 75 , 86 , 1 , 19

13) 17 , 14 , 3 , 63 , 33

14) 96 , 25 , 97 , 75 , 15 , 100 , 28 , 21 , 34

15) 48 , 70 , 97 , 40 , 46 , 49 , 75 , 100 , 25

Answers

1. _____
2. _____
3. _____
4. _____
5. _____
6. _____
7. _____
8. _____
9. _____
10. _____
11. _____
12. _____
13. _____
14. _____
15. _____

1-10	93	87	80	73	67	60	53	47	40	33
11-15	27	20	13	7	0					

Finding Range

Name: **Answer Key**

Find the range of each set of numbers.

1) 36 , 57 , 88 , 20 , 37 , 10 , 9 , 87

2) 56 , 80 , 32 , 42 , 89 , 79 , 60 , 17

3) 16 , 54 , 25 , 5 , 4 , 73

4) 78 , 11 , 78 , 91 , 9 , 42 , 5

5) 50 , 24 , 99 , 76 , 42

6) 50 , 9 , 35 , 20 , 19 , 4 , 14 , 44

7) 64 , 54 , 39 , 48 , 98 , 75 , 30 , 75

8) 64 , 93 , 53 , 87 , 7 , 9 , 96

9) 11 , 27 , 40 , 64 , 66 , 20 , 82

10) 37 , 78 , 44 , 81 , 81 , 18 , 71 , 40 , 46

11) 2 , 73 , 77 , 3 , 86 , 22 , 80 , 53

12) 41 , 47 , 59 , 10 , 75 , 86 , 1 , 19

13) 17 , 14 , 3 , 63 , 33

14) 96 , 25 , 97 , 75 , 15 , 100 , 28 , 21 , 34

15) 48 , 70 , 97 , 40 , 46 , 49 , 75 , 100 , 25

Answers

1. **79**
2. **72**
3. **69**
4. **86**
5. **75**
6. **46**
7. **68**
8. **89**
9. **71**
10. **63**
11. **84**
12. **85**
13. **60**
14. **85**
15. **75**

1-10	93	87	80	73	67	60	53	47	40	33
11-15	27	20	13	7	0					